Lerne eine Mal-Reihe: 2 x 4

2 x 4 = 8

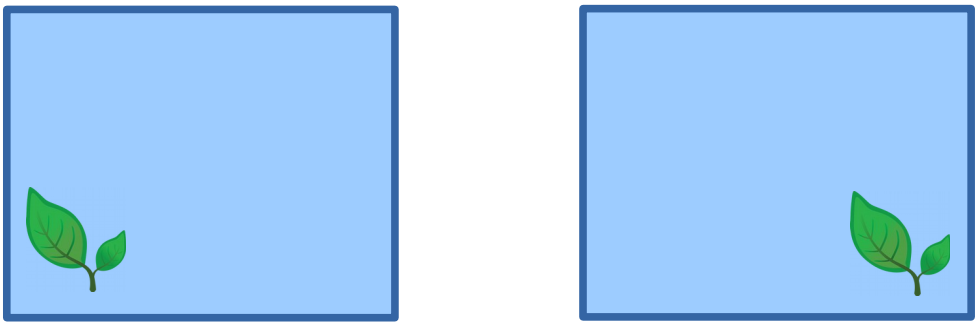

Zwei Aquarien

2 x 4 = 8

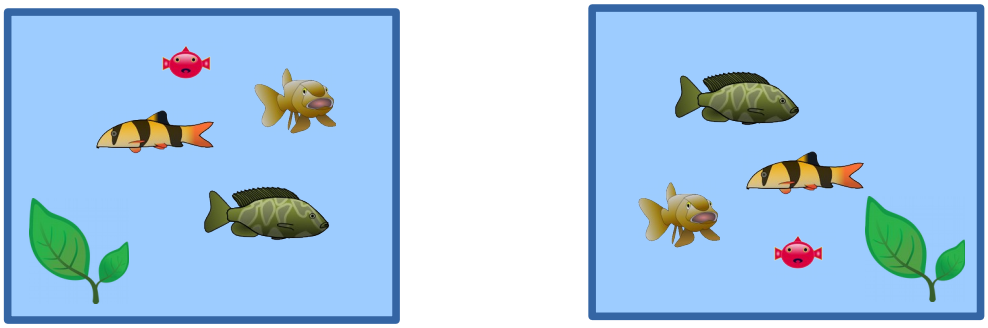

2 Aquarien

4 Fische in jedem

---

2 Gruppen von Fischen

4 + 4 = 8

8 Fische insgesamt

4

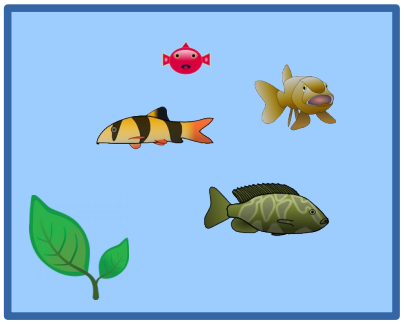

4

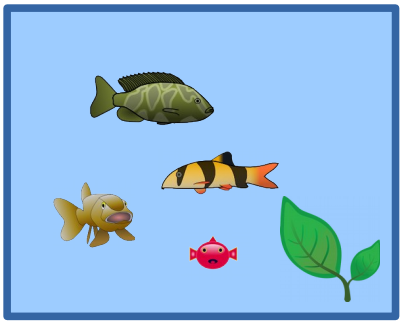

2 x 4 = 8 **4 x 2 = 8**

2

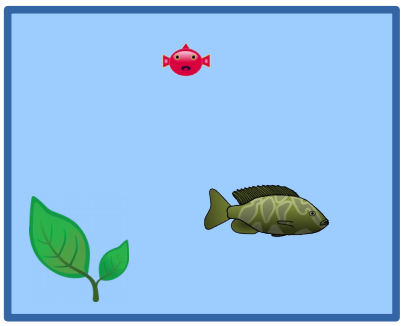

2

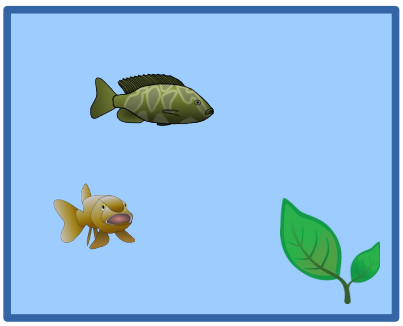

2

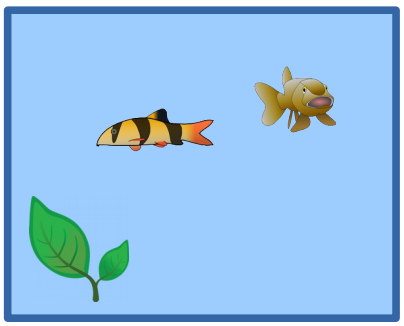

2

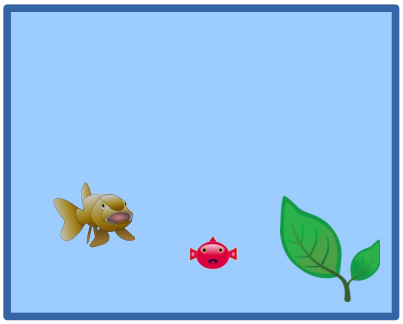