Lerne eine Mal-Reihe: 8 x 9

8 x 9 = 72

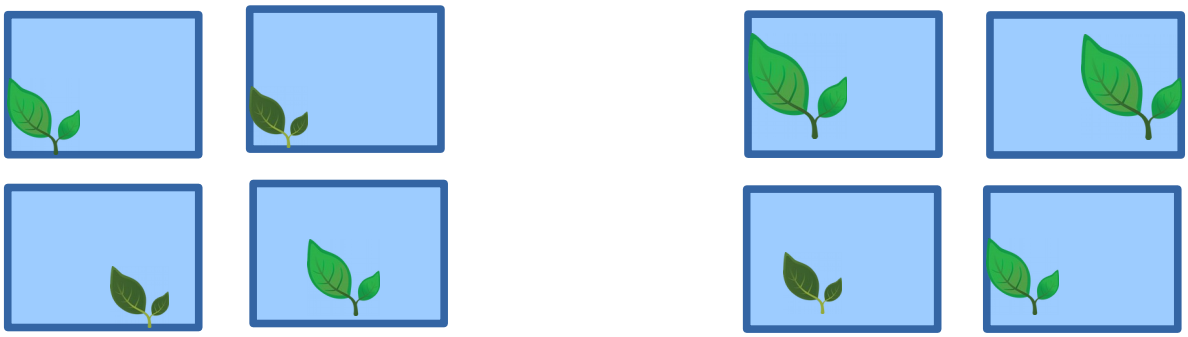

acht Aquarien

9 x 8 = 72 8 x 9 = 72

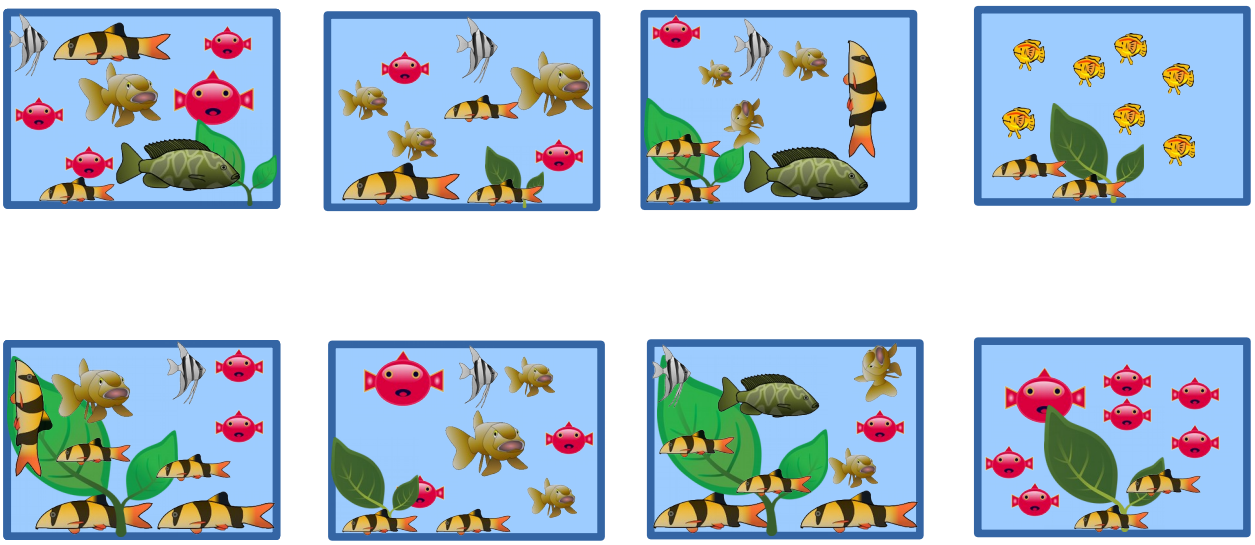

9 Fische in jedem

---

8 Gruppen von Fischen

8 + 8 + 8 + 8 + 8 + 8 + 8 + 8 + 8 = 72

72 Fische insgesamt

9 x 8 = 72 8 x 9 = 72

8

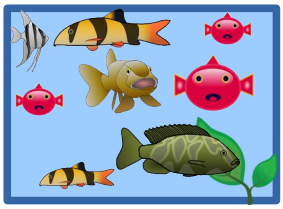

8

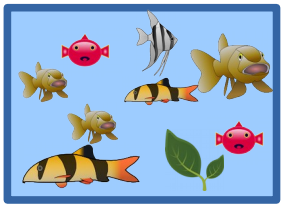

8

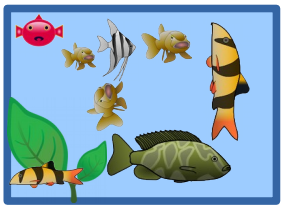

8

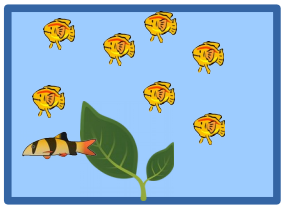

8

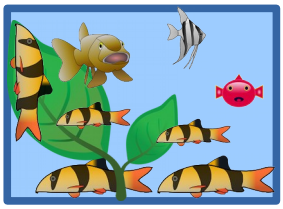

8

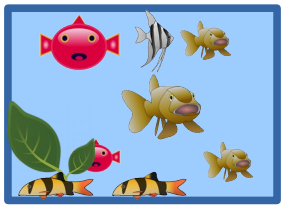

8

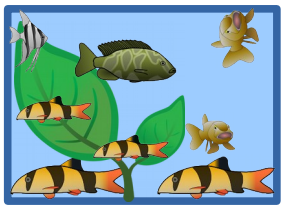

8

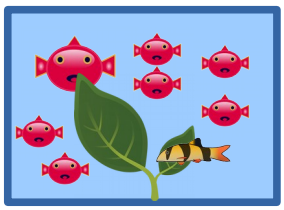

8

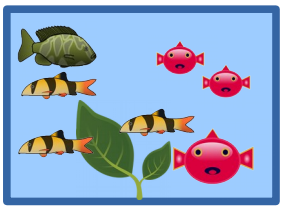

9

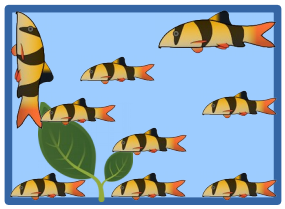

9

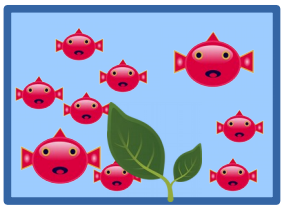

9

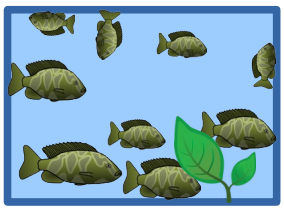

9

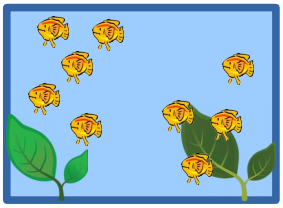

9

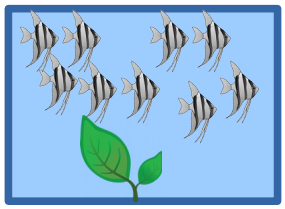

9

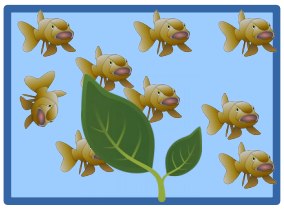

9

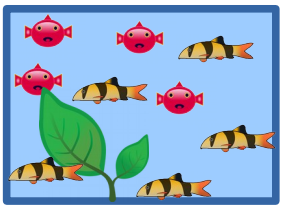

9

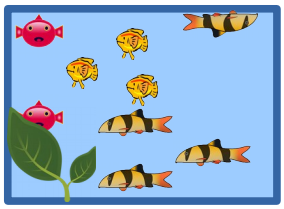