Lerne eine Mal-Reihe: 7 x 8

7 x 8 = 63

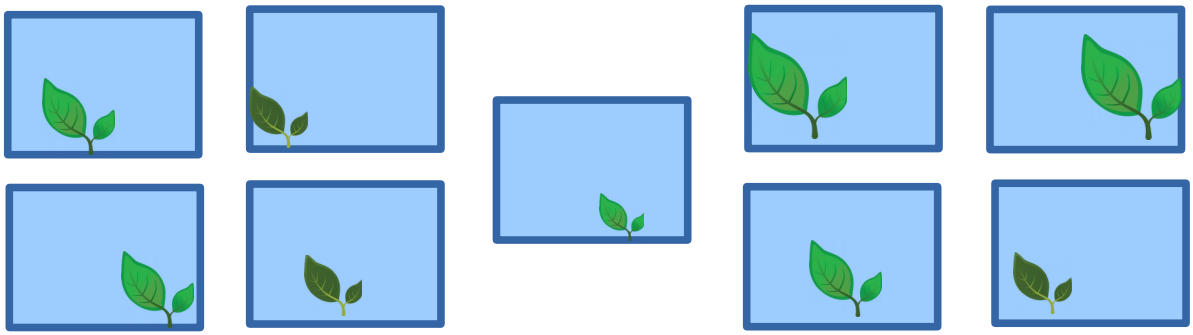

neun Aquarien

9 x 7 = 63 7 x 9 = 63

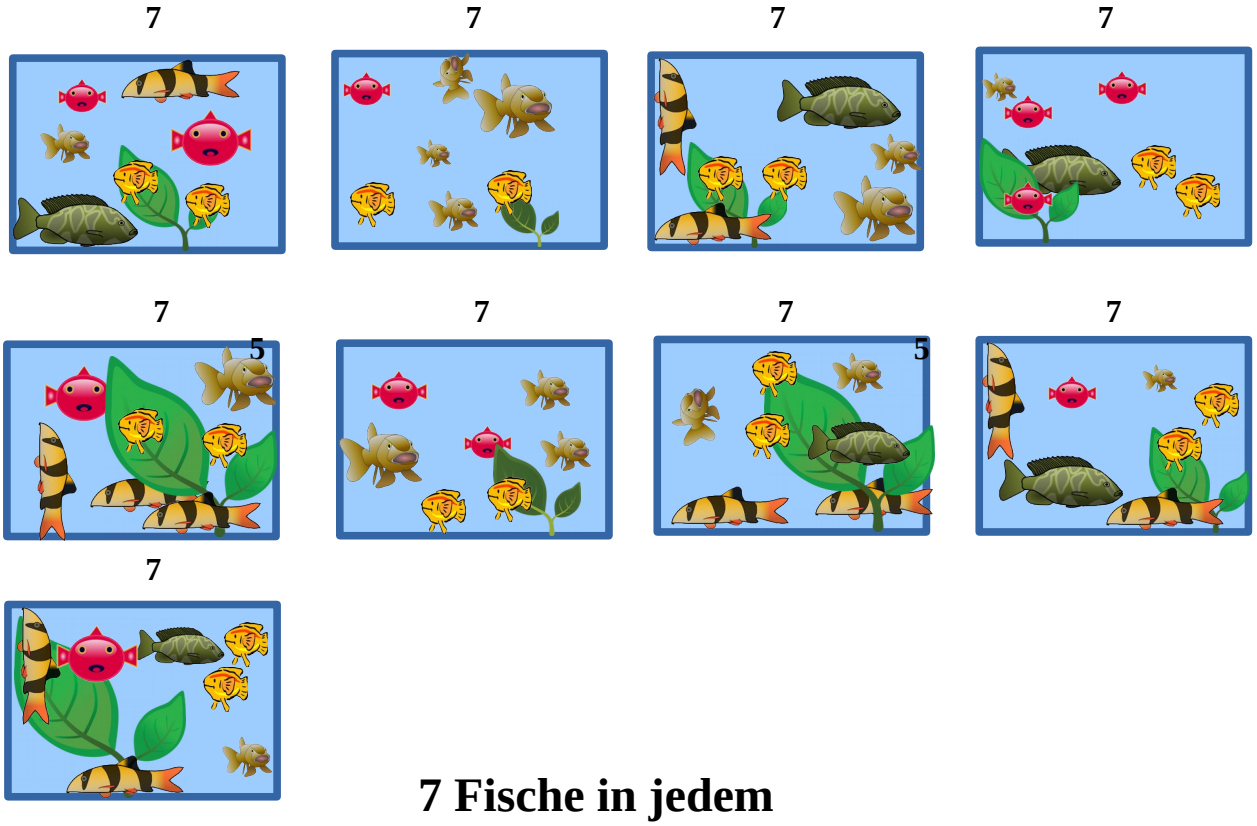

7 Fische in jedem

---

9 Gruppen von Fischen

7 + 7 + 7 + 7 + 7 + 7 + 7 + 7 + 7 = 63

63 Fische insgesamt

9 9 9 9

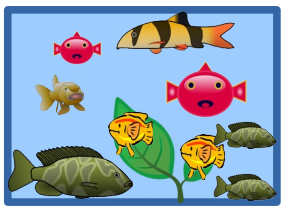
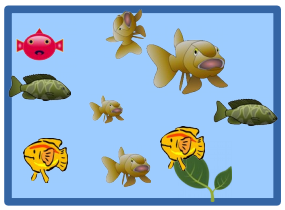
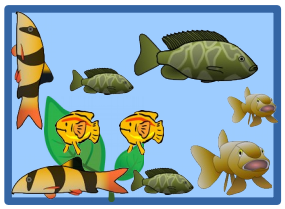
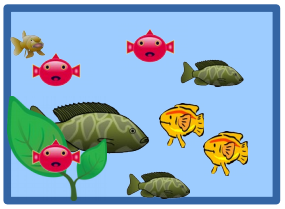

9 9 9 9

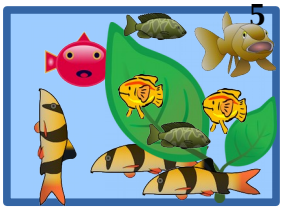
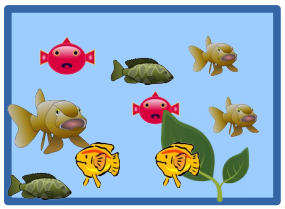
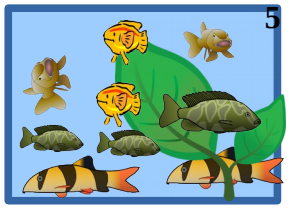
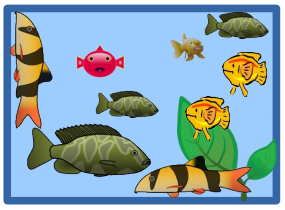

9

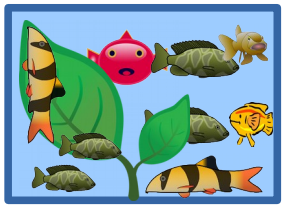

9 x 7 = 63 7 x 9 = 63

7 7 7

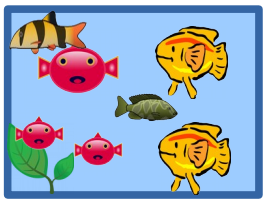
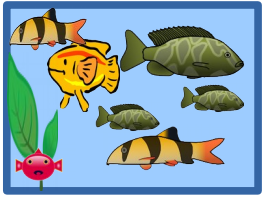
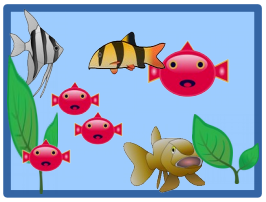

7 7 7

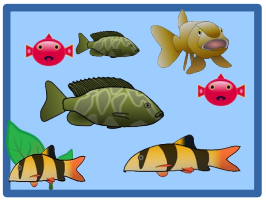
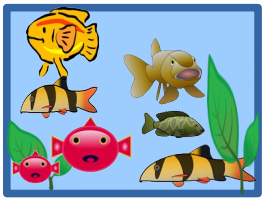
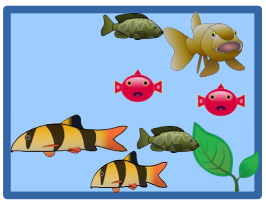

7 7 7

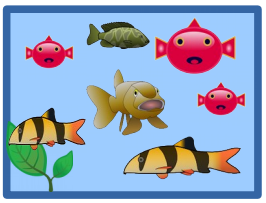
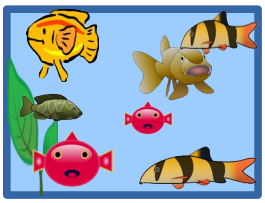
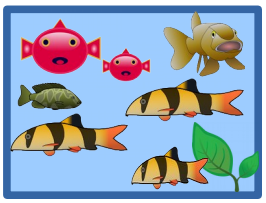