Lerne eine Mal-Reihe: 7 x 8

7 x 8 = 56

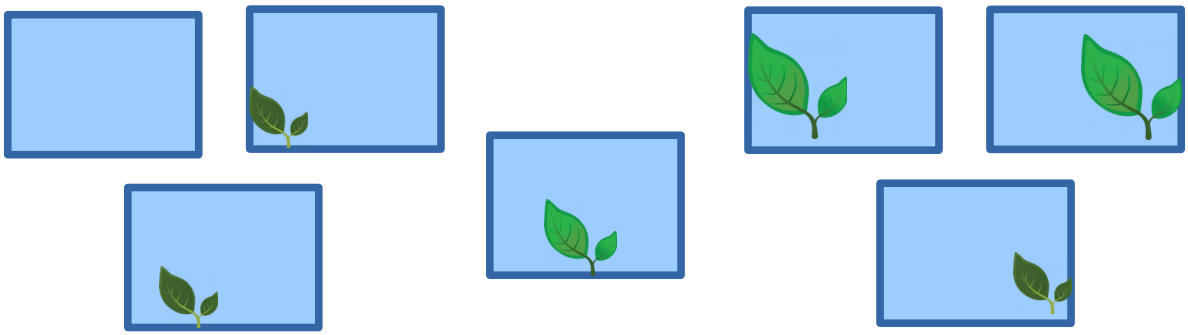

acht Aquarien

8 x 7 = 56 7 x 8 = 56

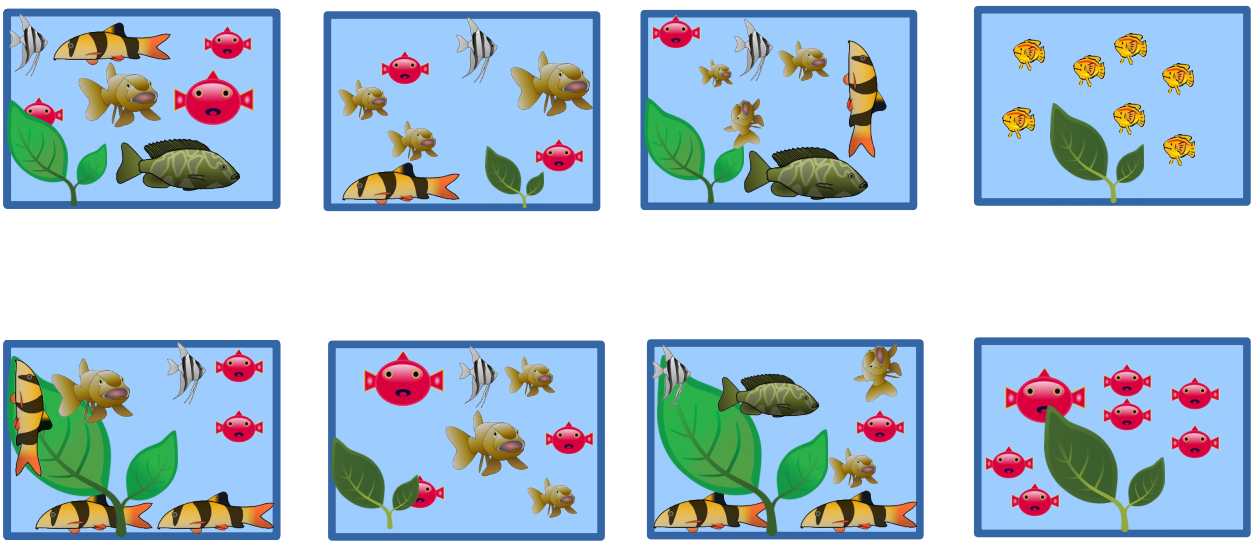

7 Fische in jedem

---

8 Gruppen von Fischen

7 + 7 + 7 + 7 + 7 + 7 + 7 + 7 = 56

56 Fische insgesamt

7 7 7 7

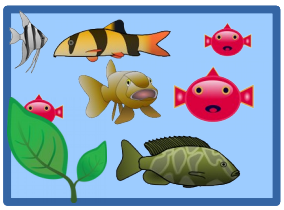
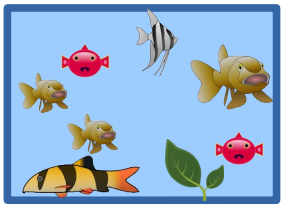
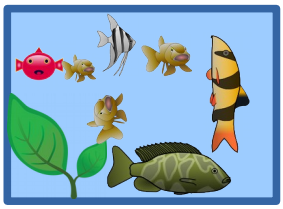
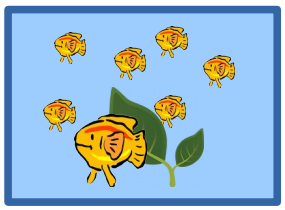

7 7 7 7

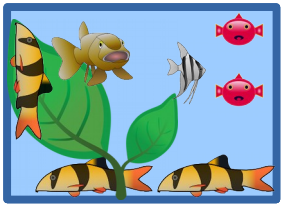
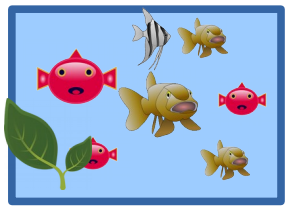
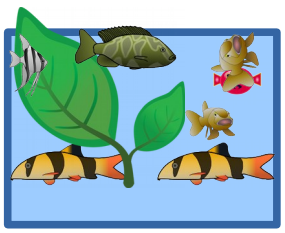
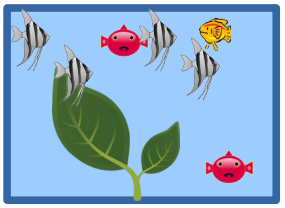

7 x 8 = 56 8 x 7 = 56

8 8

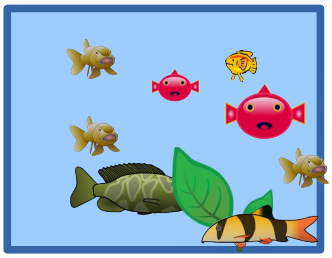
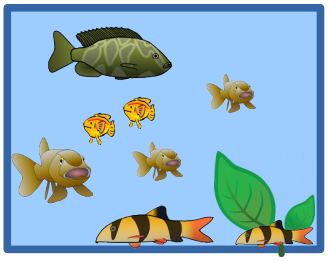

8 8

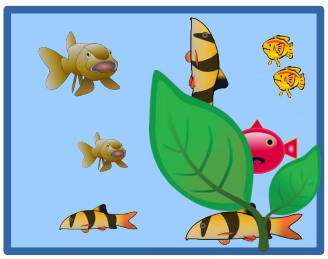
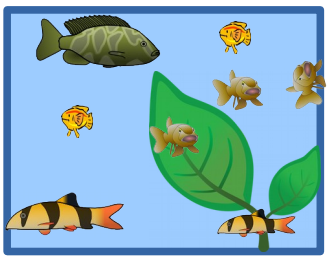

8 8

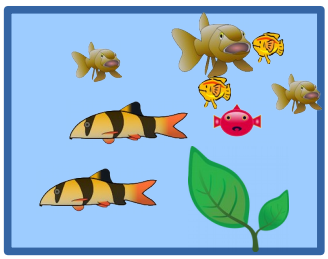
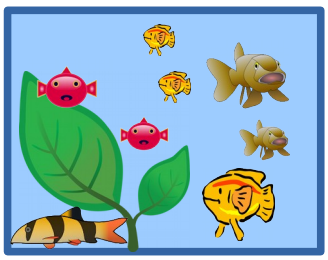

8

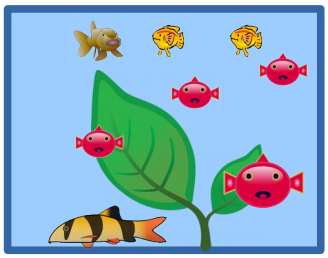