Lerne eine Mal-Reihe: 5 x 9

9 x 5 = 45

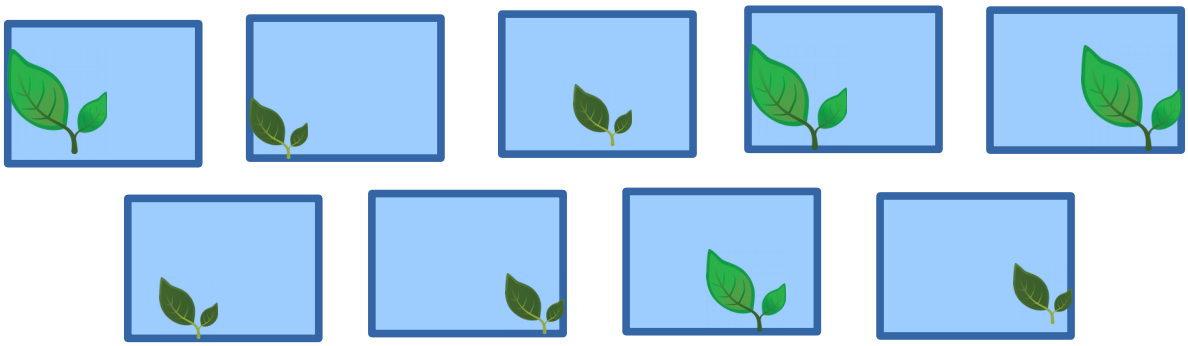

neun Aquarien

9 x 5 = 45 5 x 9 = 45

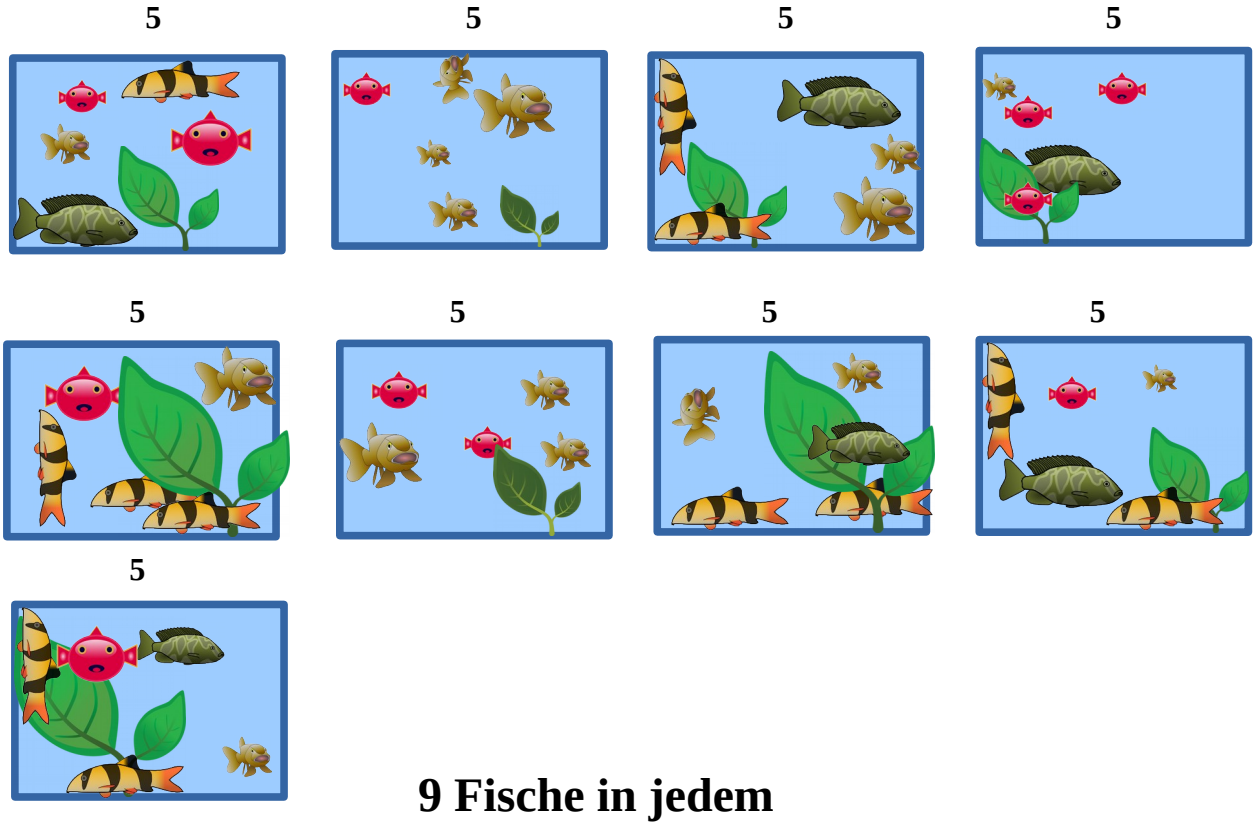

9 Fische in jedem

---

9 Gruppen von Fischen

5 + 5 + 5 + 5 + 5 + 5 + 5 + 5 + 9 = 45

45 Fische insgesamt

5

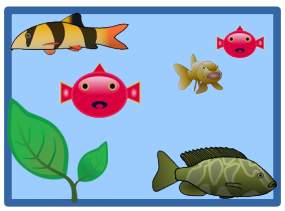

5

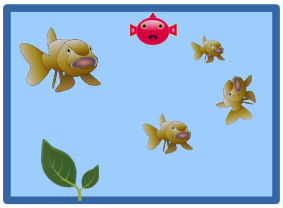

5

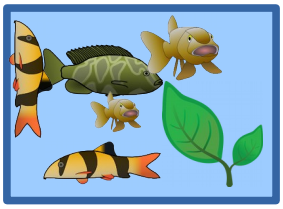

5

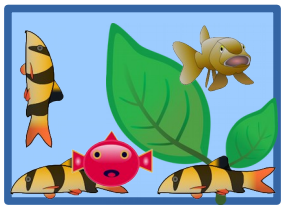

5

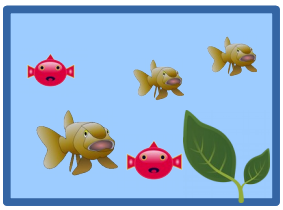

5

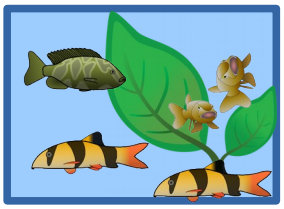

5

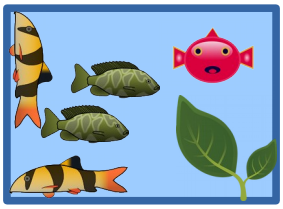

5

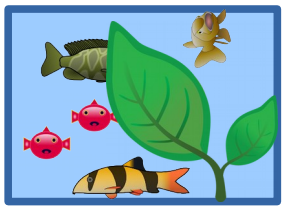

9 x 5 = 45 5 x 9 = 45

9

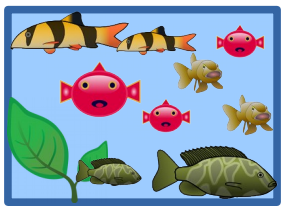

9

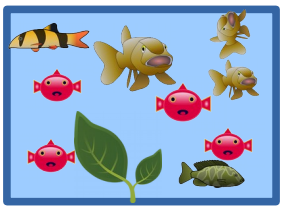

9

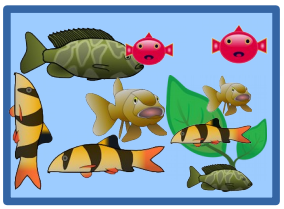

9

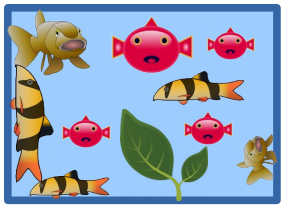

9

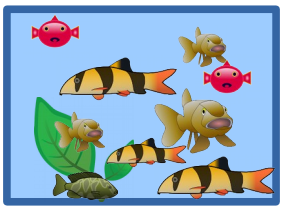