Lerne eine Mal-Reihe: 3 x 6

3 x 6 = 18

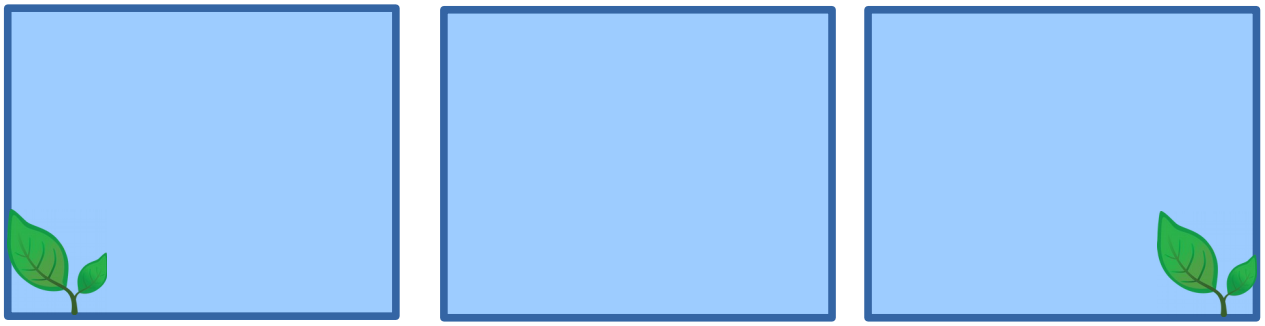

Drei Aquarien

3 x 6 = 18

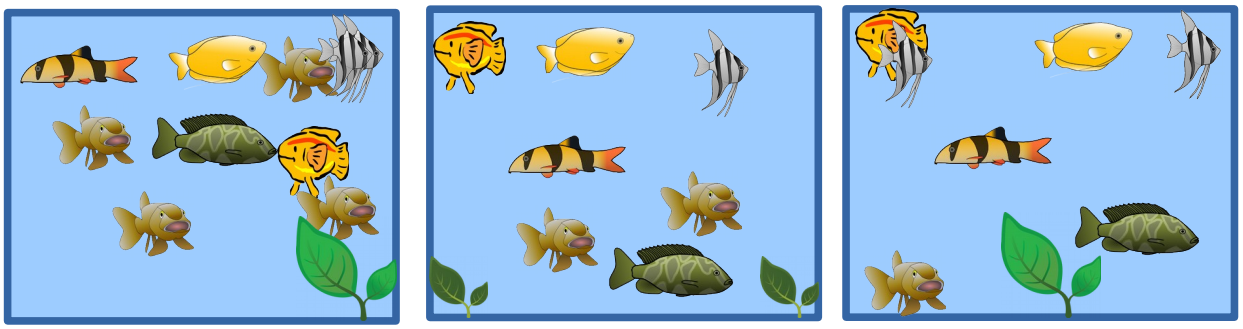

3 Aquarien

6 Fische in jedem

---

3 Gruppen von Fischen

3 + 3 + 3 + 3 + 3 + 3 = 18

18 Fische insgesamt

6 6 6

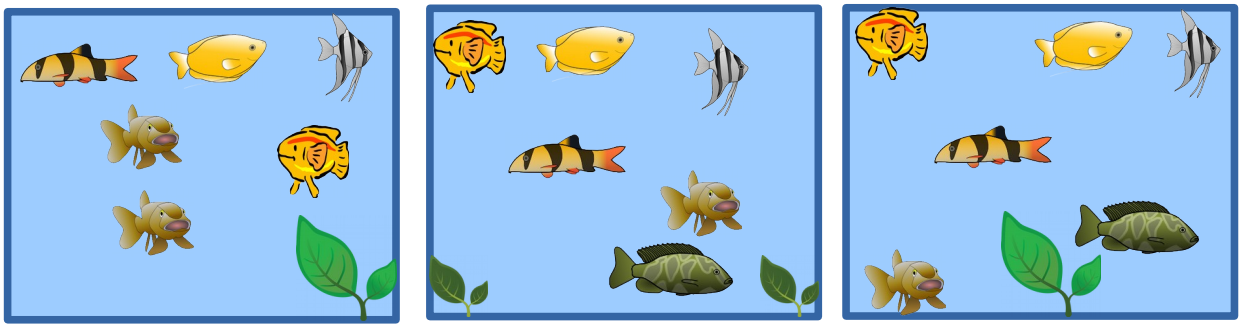

3 x 6 = 18 6 x 3 = 18

3 3 3

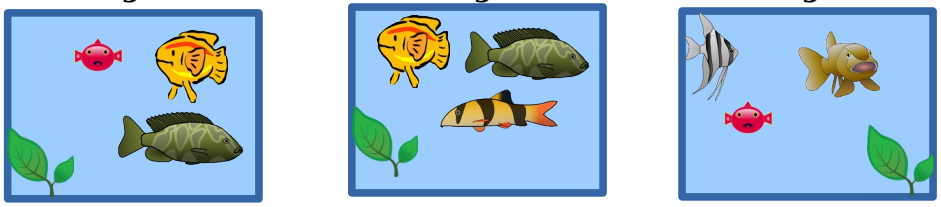

3 3

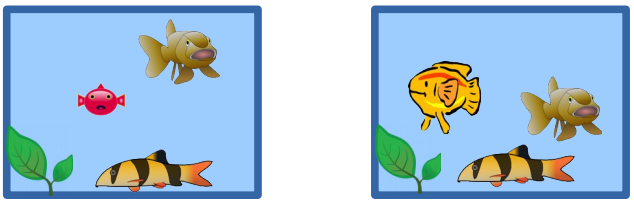

3

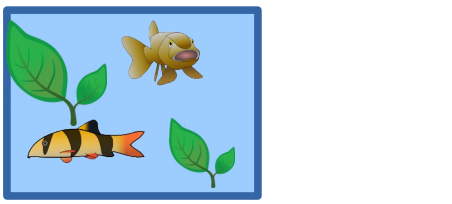