Lerne eine Mal-Reihe: 3 x 4

3 x 4 = 12

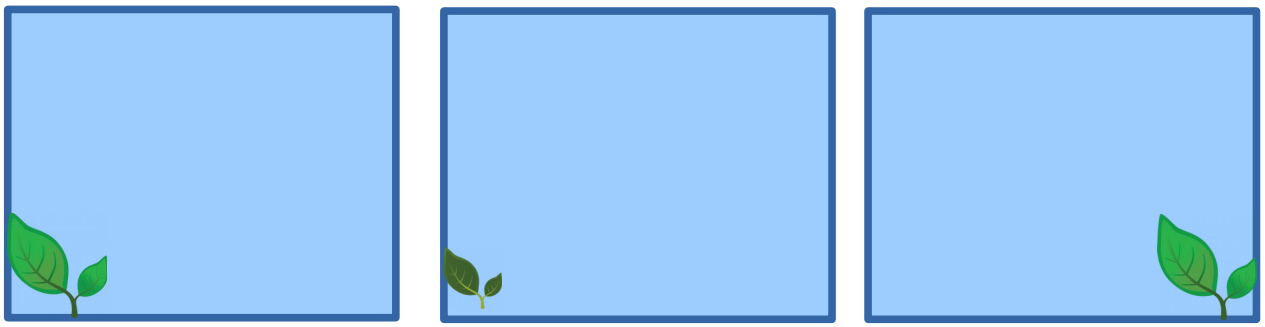

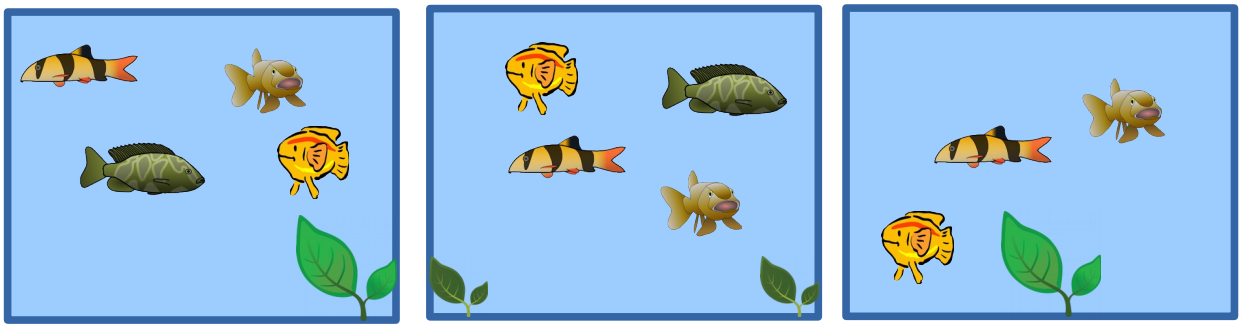

Drei Aquarien

3 x 4 = 12

3 Aquarien

4 Fische in jedem

---

3 Gruppen von Fischen

3 + 3 + 3 + 3 = 12

12 Fische insgesamt

4 **4** **4**

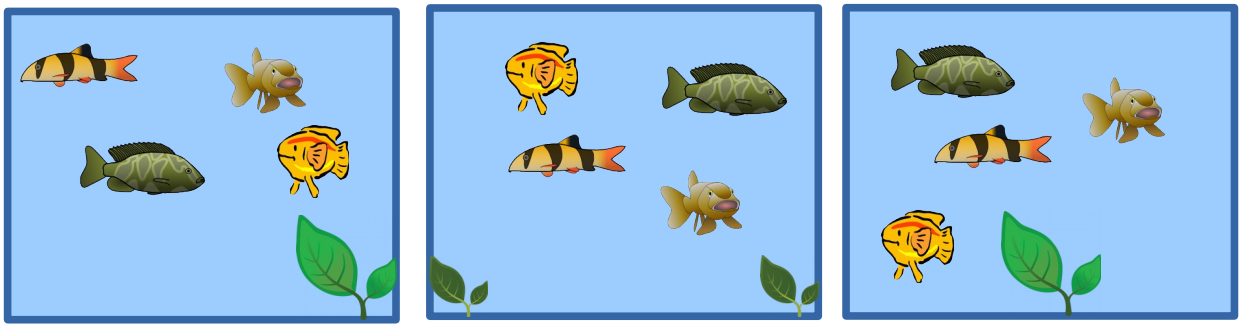

3 x 4 = 12 4 x 3 = 12

3 **3**

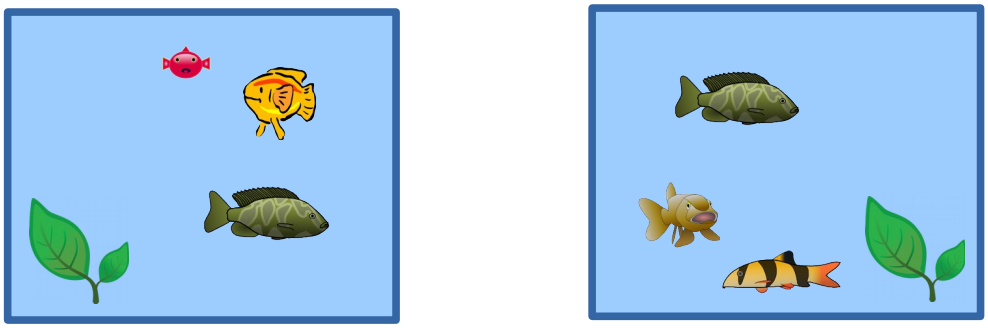

3 **3**

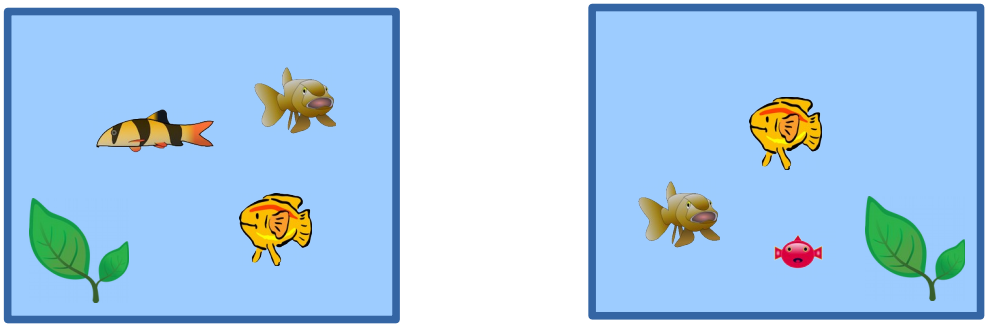