Lerne eine Mal-Reihe: 2 x 3

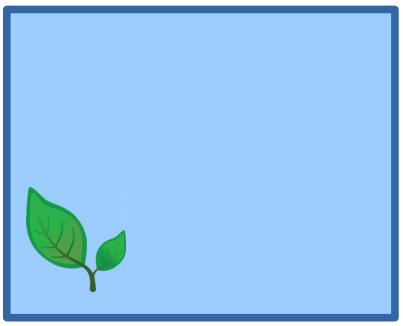

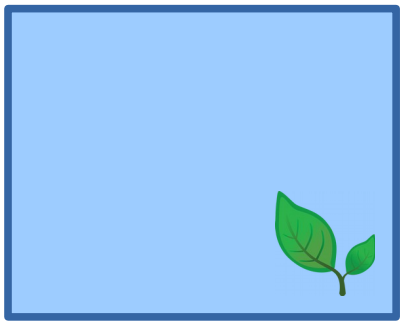

2 x 3 = 6

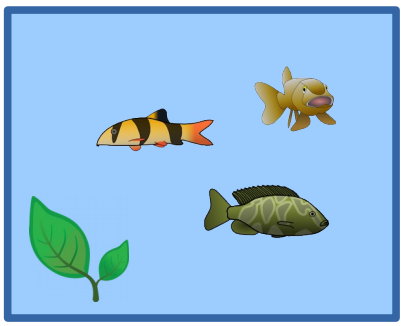

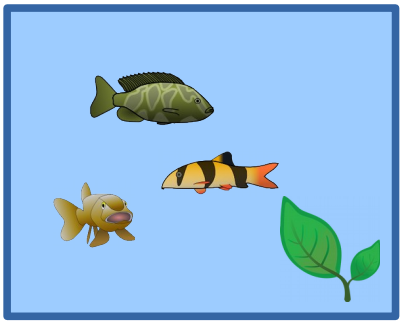

Zwei Aquarien

2 x 3 = 6

2 Aquarien

3 Fische in jedem

---

2 Gruppen von Fischen

3 + 3 = 6

6 Fische insgesamt

2 **2** **2**

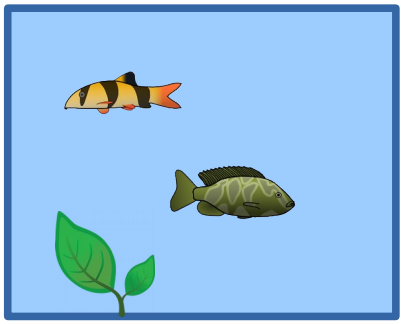

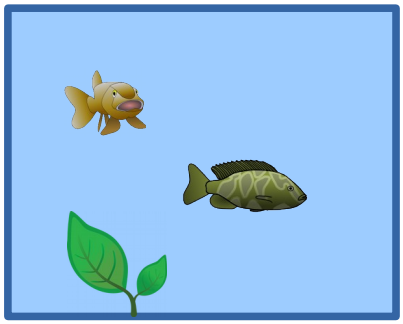

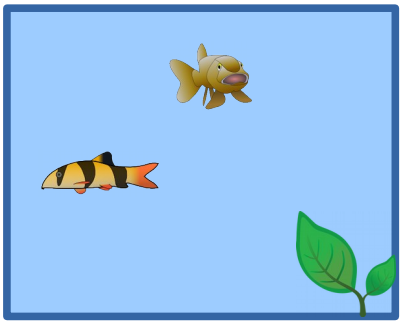

2 x 3 = 6 **3 x 2 = 6**

3 **3**

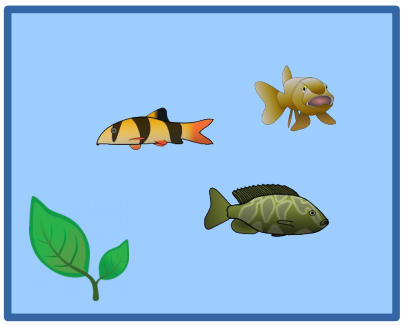

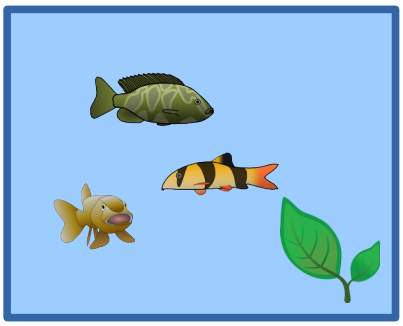