Zählen in 2er Schritten & Stellenwert

A) . Zähle in Zweierschritten und beschrifte die Ecken mit geraden Zahlen.

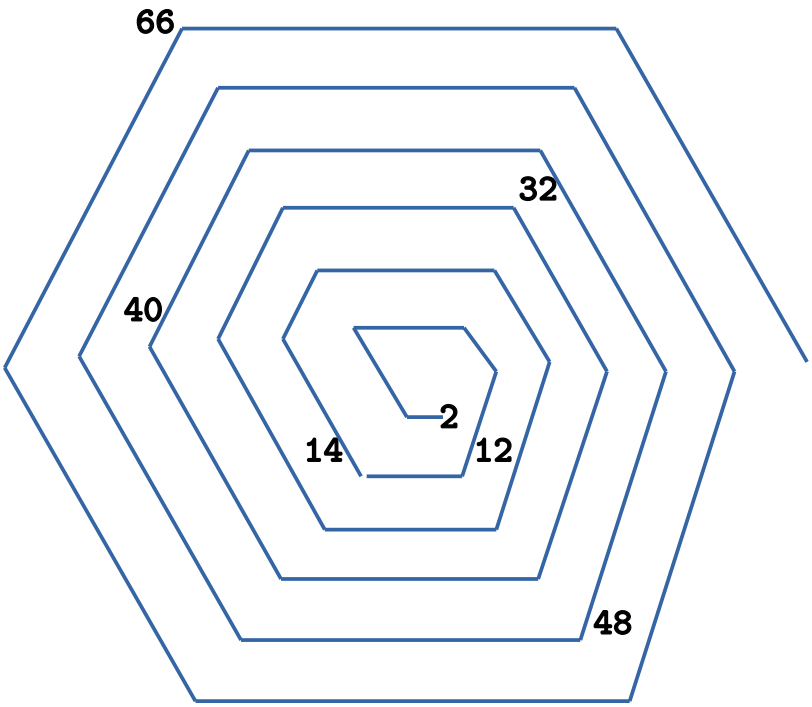

B) . Mache Zahlen mit Hundertern, Zehnern und Einern. Verbinde die gleichen Zahlen.

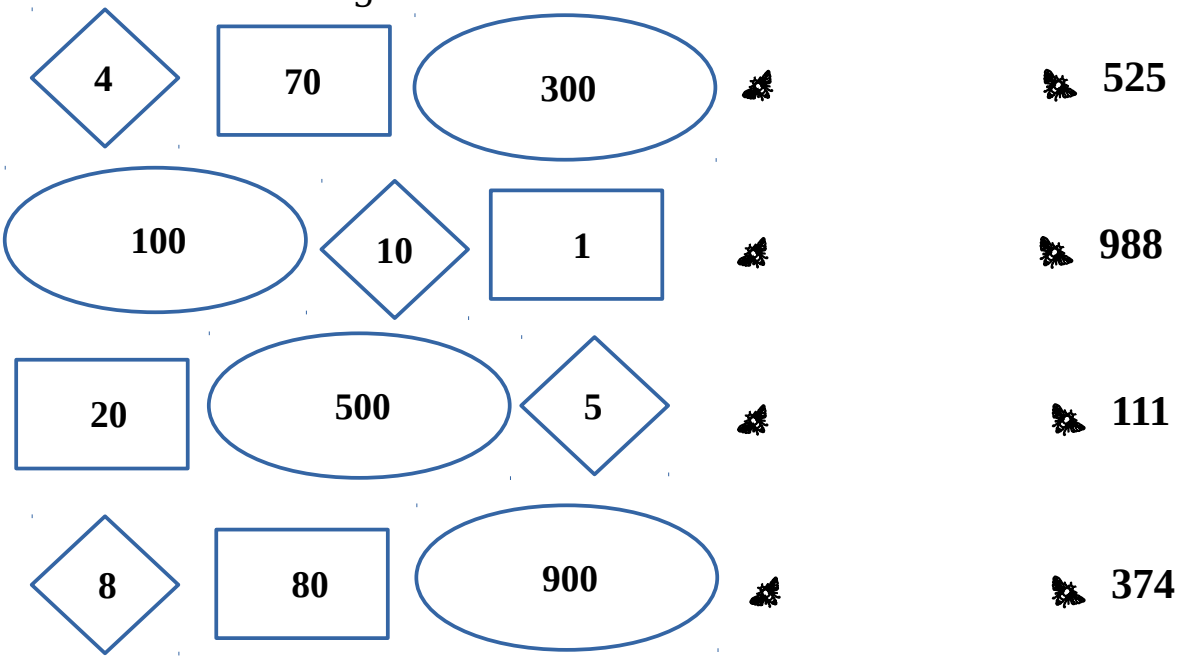